Examination	**ENM061 Power Electronic Converters**
Date and time	Monday April 10th, 2017, 14:00 – 18:00
Teacher responsible:	Mebtu Beza, tel. +46317721617
Authorised Aids:	Chalmers-approved calculator (Casio FX82..., Texas Instruments Ti-30... and Sharp EL-W531...)
Grades:	U, 3, 4 or 5. (The limit for 3 on the exam is 20p, 4 is 30p and 5 is 40p. The maximum number of points is 50p.)

The questions are not arranged in any kind of order and a formula sheet is attached in the last page.

For those of you, who want the result of this exam to be reported to ENM60 (a previous version of the course), please write the course code 'ENM060' on the cover of the exam answer sheet. All others who sit for the ENM061 exam should write the course code 'ENM061' as expected.

---

1) Briefly answer the following questions. (6 points)

(a) What is the difference between a diode, a thyristor and a MOSFET?
(b) Describe how the use of an air-gap in an inductor increases the maximum saturating current and hence its operating range in DC/DC converters?
(c) Explain the purpose of using an isolation transformer in power electronic converters.

2)

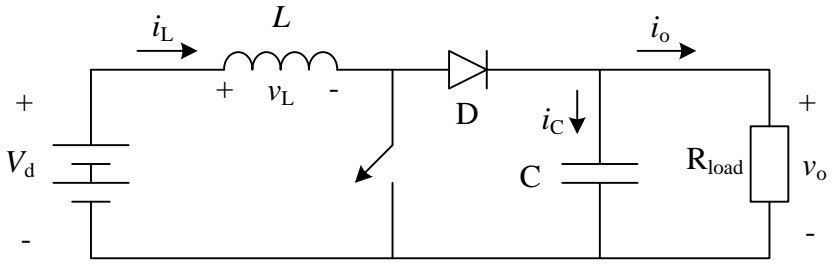

A step-up converter with ideal components shown below operates with an output voltage (V_o) of 20V and an output power (P_o) of 40W for an input voltage (V_d) of 12V and a switching frequency (f_{sw}) of 20 kHz. (8 points)

(a) Find the minimum inductance (L) for the converter to operate in continuous conduction mode (CCM).
(b) Calculate the inductance (L) in order to obtain the peak-to-peak current ripple in the inductor to be 10% of the average output current.
(c) Using the result in part (b), plot the inductor and capacitor current waveforms. Show the important points clearly.
(d) Using the capacitor current plotted in part (c), calculate the minimum capacitance (C) in order to limit the maximum peak-to-peak output voltage ripple to 1% of the average output voltage.

3)

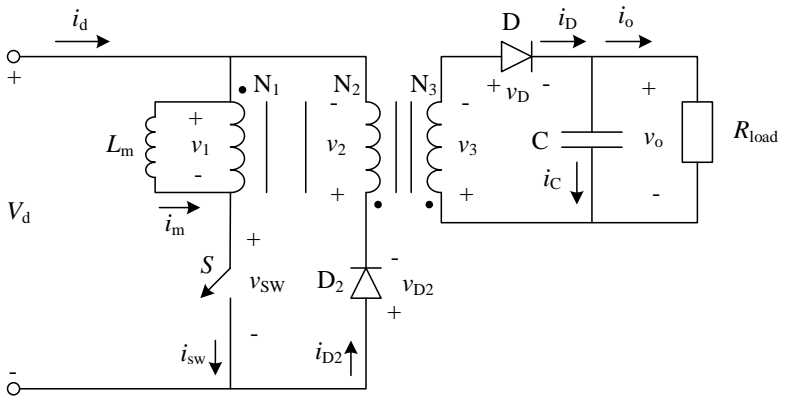

The flyback converter below has a protective winding (N_2) with the total turns ratio of the transformer given by $N_1 : N_2 : N_3 = 1:2:1$ and input voltage $V_d = 20V$. The switching frequency $f_{sw} = 20kHz$, the duty cycle $D = 0.2$ and the mutual inductance $L_m = 100\mu H$. For $R_{load} = 30\Omega$, calculate the average output voltage V_o and sketch the waveforms for v_{sw}, i_d and i_D. [*Hint: you have to first decide if the converter is operating in continuous or discontinuous conduction mode*] (6 points)

4)

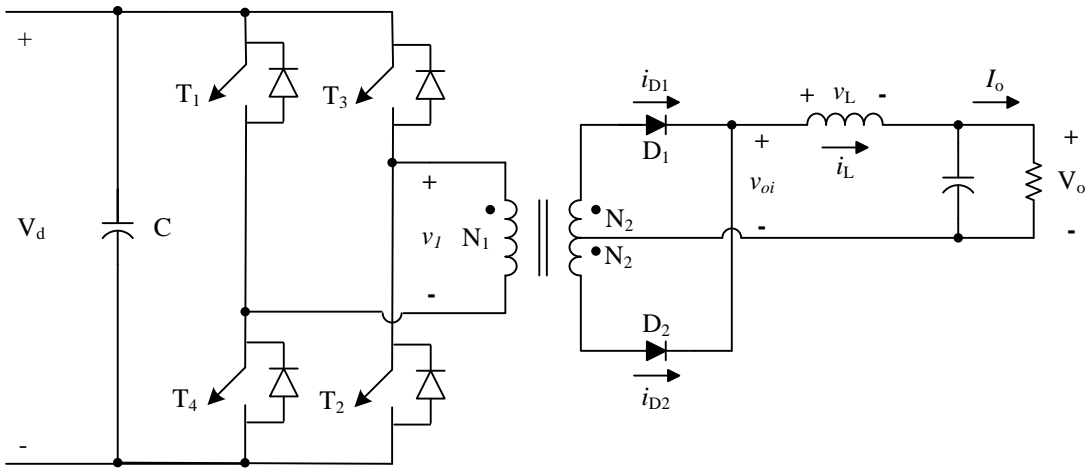

For an isolated full-bridge DC/DC converter shown below operating in continuous conduction mode (CCM), (6 points)

(a) Roughly sketch the waveforms for i_L, i_{D1} and i_{D2} for one switching cycle.
(b) Derive the expression for the output to input voltage ratio (V_o/V_d).
(c) What is the advantage and disadvantage of using the full-bridge converter instead of a half-bridge DC/DC converter?

5)

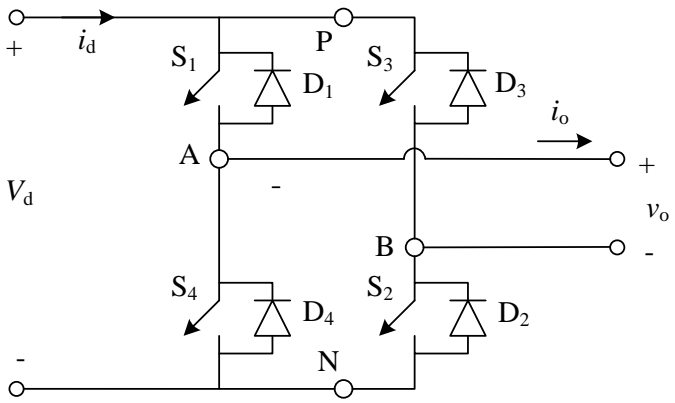

For the single-phase inverter shown below with an input voltage $V_d = 300V$, (12 points)

(a) For a square-wave operation, plot the output voltage waveform and calculate the magnitude of the fundamental component.
(b) If a purely inductive load is connected to the output of the converter in square-wave operation, roughly sketch the output current for one fundamental cycle and show which switch/diode is conducting.

(c) If a purely resistive load is connected to the output of the converter in square-wave operation, roughly sketch the output current for one fundamental cycle and show which switch/diode is conducting.
(d) For the inverter in PWM operation, calculate the magnitude of maximum fundamental voltage in the linear region (i.e., modulation index, $m_a \leq 1.0$).
(e) What are the advantages and disadvantages of using a square-wave or a PWM operation?
(f) What are the advantages and disadvantages of using a three-phase inverter instead of a single-phase inverter for a certain application?

6)

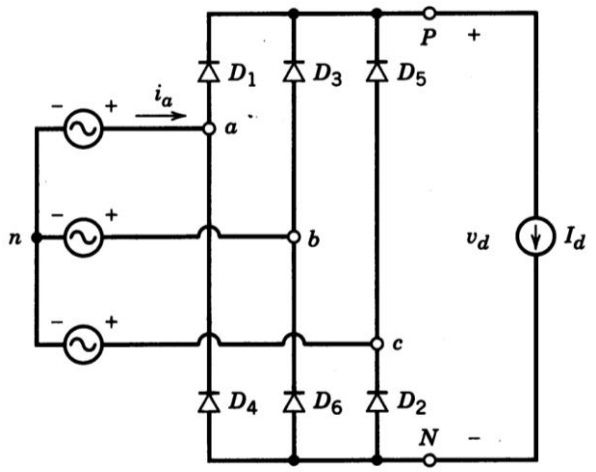

The three-phase diode rectifier shown below is used with a current-stiff load with $I_d = 10$A and a negligible source inductance. The system operates with a $50Hz$ balanced 3-phase source with RMS Line-to-Line voltage of *300*V. (6 points)

(a) Plot the source voltage and current in phase a. what is the input displacement power factor (DPF)?
(b) Plot the output voltage waveform and calculate its average value.
(c) Explain the impact of source inductance on the average output voltage and the input DPF.

7)

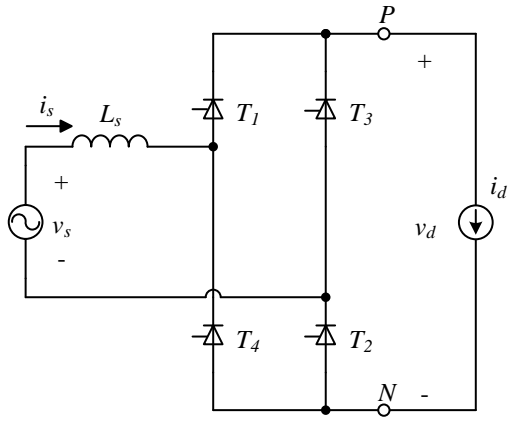

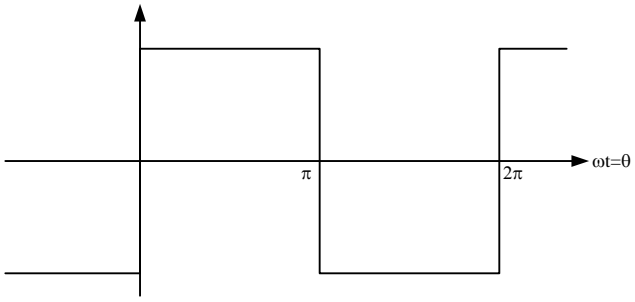

Consider the single-phase thyristor rectifier with a source inductance (L_s) of 5mH as shown below. The input is a square-wave shaped voltage with amplitude of 150V at a frequency of 50 Hz and the DC-side current (i_d) is constant at 20A. For a delay angle (α) of 40°, (6 points)

(a) Plot the source current (i_s) and the output voltage waveform (v_d).
(b) Calculate the average output voltage (V_d).
(c) What is the impact of the source inductance on the average output voltage?

Formula sheet for the Midterm exam of Power Electronic Converters (ENM061)

Fourier calculations

Table 3-1 Use of Symmetry in Fourier Analysis

Symmetry	*Condition Required*	a_h and b_h
Even	$f(-t) = f(t)$	$b_h = 0 \quad a_h = \frac{2}{\pi}\int_0^{\pi} f(t)\cos(h\omega t)\, d(\omega t)$
Odd	$f(-t) = -f(t)$	$a_h = 0 \quad b_h = \frac{2}{\pi}\int_0^{\pi} f(t)\sin(h\omega t)\, d(\omega t)$
Half-wave	$f(t) = -f(t + \frac{1}{2}T)$	$a_h = b_h = 0$ for even h $a_h = \frac{2}{\pi}\int_0^{\pi} f(t)\cos(h\omega t)\, d(\omega t)$ for odd h $b_h = \frac{2}{\pi}\int_0^{\pi} f(t)\sin(h\omega t)\, d(\omega t)$ for odd h
Even quarter-wave	Even and half-wave	$b_h = 0$ for all h $a_h = \begin{cases} \frac{4}{\pi}\int_0^{\pi/2} f(t)\cos(h\omega t)\, d(\omega t) & \text{for odd } h \\ 0 & \text{for even } h \end{cases}$
Odd quarter-wave	Odd and half-wave	$a_h = 0$ for all h $b_h = \begin{cases} \frac{4}{\pi}\int_0^{\pi/2} f(t)\sin(h\omega t)\, d(\omega t) & \text{for odd } h \\ 0 & \text{for even } h \end{cases}$

Definition of RMS-value:

$$F_{RMS} = \sqrt{\frac{1}{T}\int_{t_o}^{t_o+T} f(t)^2 dt}$$

Definition of RMS-value with Fourier-series:

$$F_{RMS} = \sqrt{F_0^2 + \sum_{n=1}^{\infty} F_n^2} = \sqrt{\left(\frac{a_0}{2}\right)^2 + \sum_{n=1}^{\infty}\left(\frac{\sqrt{a_n^2 + b_n^2}}{\sqrt{2}}\right)^2}$$

Trigonometry

$$\sin^2(\alpha) + \cos^2(\alpha) = 1$$

$$\sin(\alpha+\beta) = \sin(\alpha)\cos(\beta) + \cos(\alpha)\sin(\beta) \qquad \sin(\alpha-\beta) = \sin(\alpha)\cos(\beta) - \cos(\alpha)\sin(\beta)$$

$$\cos(\alpha+\beta) = \cos(\alpha)\cos(\beta) - \sin(\alpha)\sin(\beta) \qquad \cos(\alpha-\beta) = \cos(\alpha)\cos(\beta) + \sin(\alpha)\sin(\beta)$$

$$\sin(\alpha)\sin(\beta) = \frac{1}{2}\left(\cos(\alpha-\beta) - \cos(\alpha+\beta)\right) \qquad \sin(\alpha)\cos(\beta) = \frac{1}{2}\left(\sin(\alpha-\beta) + \sin(\alpha+\beta)\right)$$

$$\cos(\alpha)\cos(\beta) = \frac{1}{2}\left(\cos(\alpha-\beta) + \cos(\alpha+\beta)\right)$$

$$\int \sin(ax)dx = -\frac{1}{a}\cos(ax), \quad \int x\sin(ax)dx = \frac{1}{a^2}\left(\sin(ax) - ax\cos(ax)\right), \quad \int \cos(ax)dx = \frac{1}{a}\sin(ax)$$

$$\int x\cos(ax)dx = \frac{1}{a^2}\left(\cos(ax) + ax\sin(ax)\right)$$

$$PF = \frac{P}{S} = \frac{V_s I_{s1}\cos\phi_1}{V_s I_s}, \quad DPF = \cos\phi_1, \quad \%THD_i = 100\frac{I_{dis}}{I_{s1}} = 100\frac{\sqrt{I_s^2 - I_{s1}^2}}{I_{s1}} = 100\sqrt{\sum_{h\neq 1}\left(\frac{I_{sh}}{I_{s1}}\right)^2}$$

Electromagnetics

$$e = \frac{d}{dt}\psi \qquad \psi = N\phi \qquad \phi = BA \qquad R = \frac{l}{A\mu_r\mu_0} \qquad L = \frac{\Psi}{i}$$

$$NI = R\phi = mmf \qquad N\phi = LI \qquad L = N^2/R \qquad W = \frac{1}{2}Li^2$$

Capacitor and inductor current-voltage relationship

$$i_C = C\frac{dv_C}{dt} \qquad v_L = L\frac{di_L}{dt}$$